NAME DATE

Unit 5, Section A Checkpoint

Problem 1

Select 2 representations of 200.

☐ A.

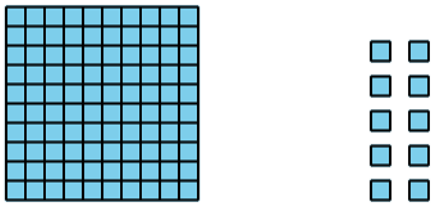

☐ B.

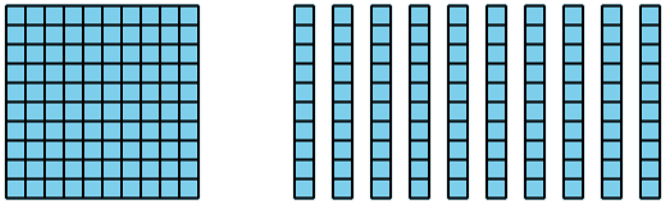

☐ C.

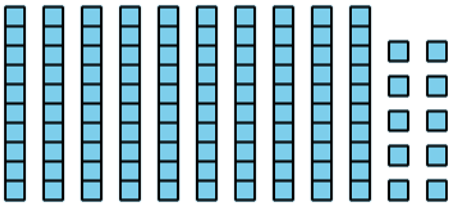

☐ D.

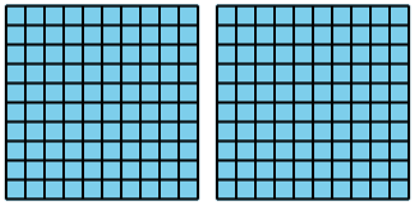

☐ E.

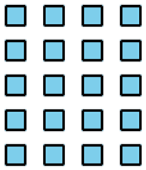

© Open Up Resources, CC BY 4.0
Download for free at openup.org

NAME DATE

Problem 2

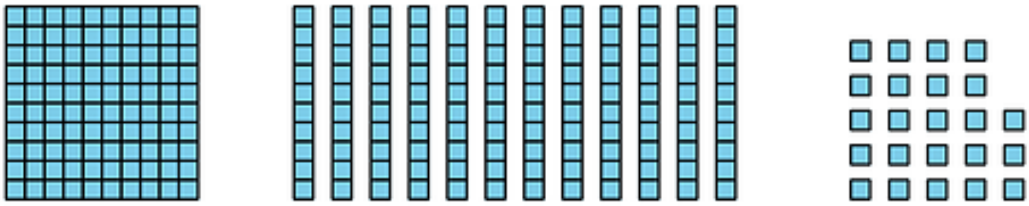

What value do these blocks represent?

a. Write your answer using numbers.

b. Write your answer using words.

Problem 3

Represent 492 using expanded form and words.

© Open Up Resources, CC BY 4.0
Download for free at openup.org